Name _____

Class _____

Date _____

Progression: Medium

Addition with Number Lines (Up to 10)

4 + 1 =

3 + 4 =

2 + 2 =

4 + 2 =

5 + 1 =

6 + 2 =

5 + 4 =

2 + 5 =

3 + 7 =

6 + 4 =

7 + 2 =

5 + 5 =

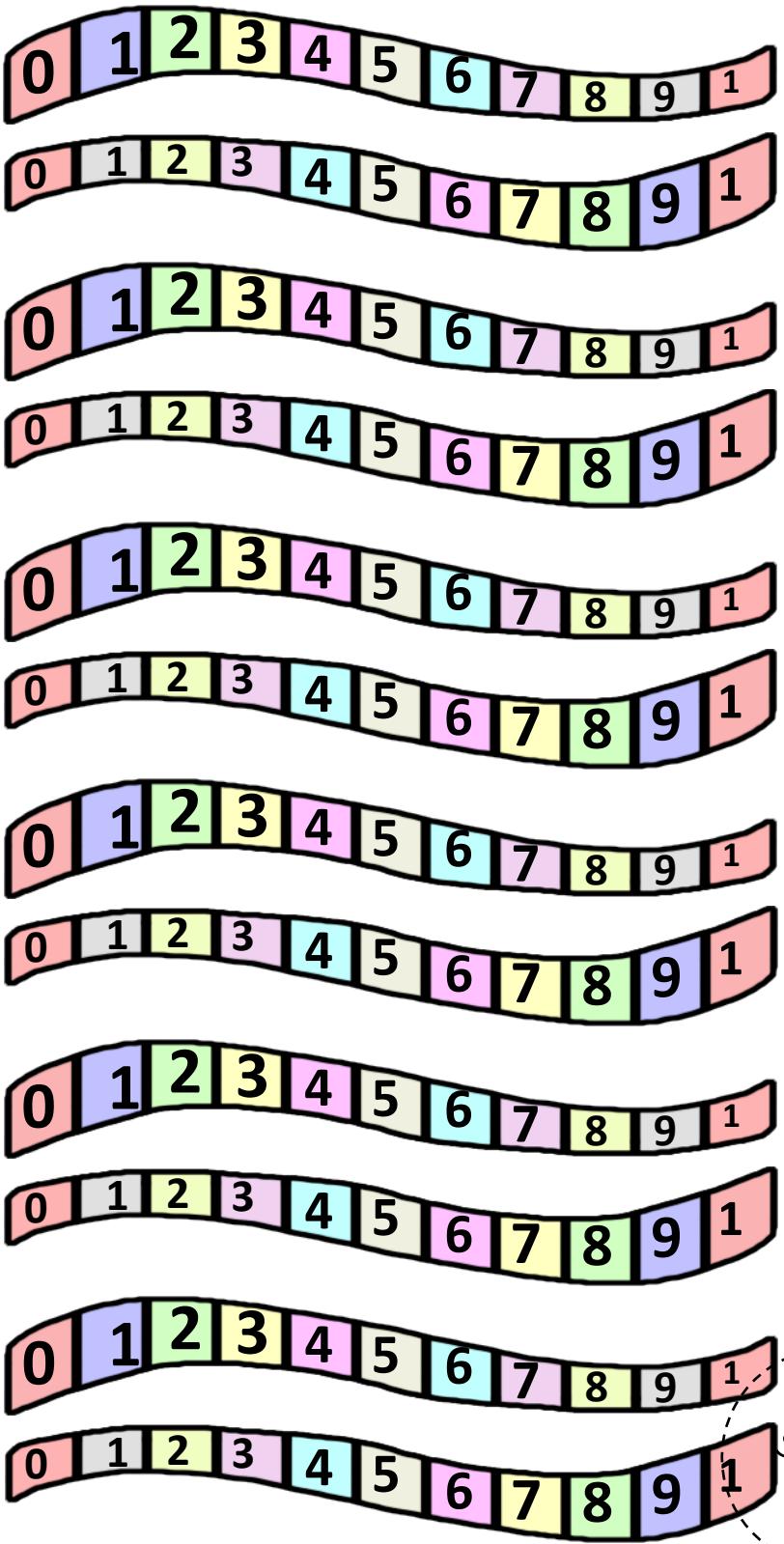

Sticker

How confidently can you add numbers using a number line?

Not confident

Fairly confident

Very confident

Your Score _____