Name _____

Class _____

Date _____

Progression: Medium Year 2

Counting in 2s, 5s and 10s

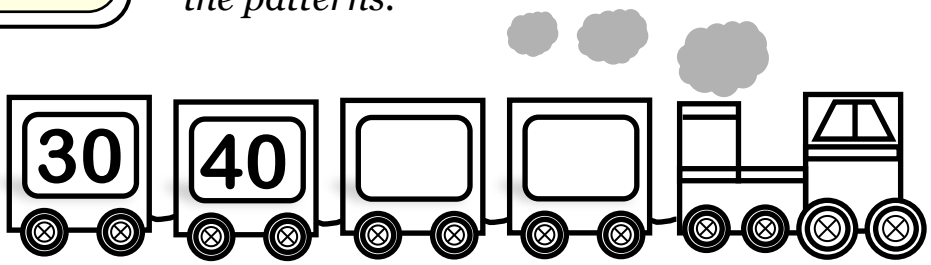

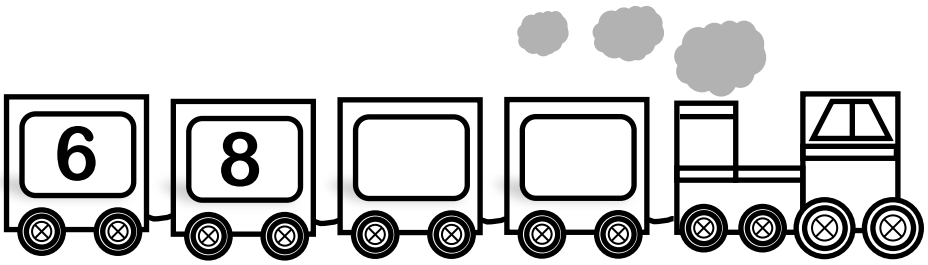

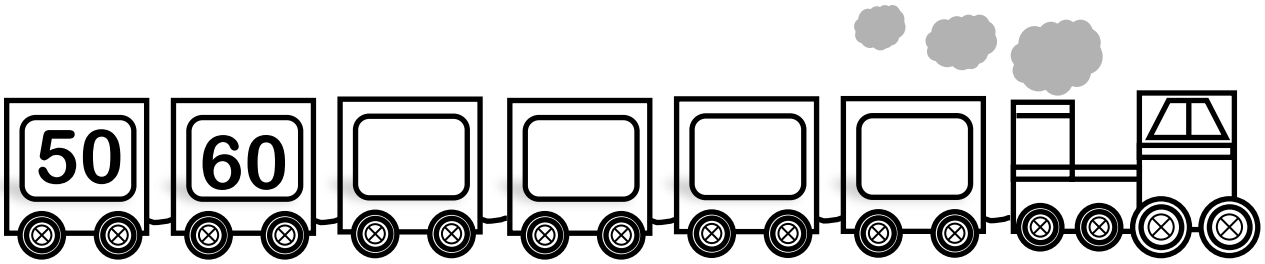

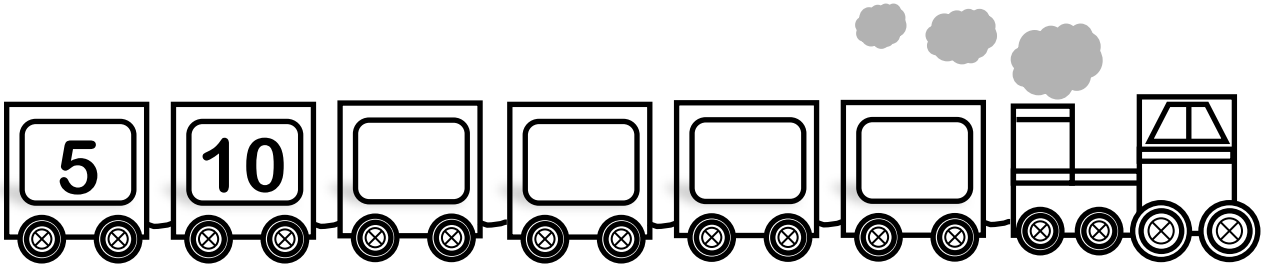

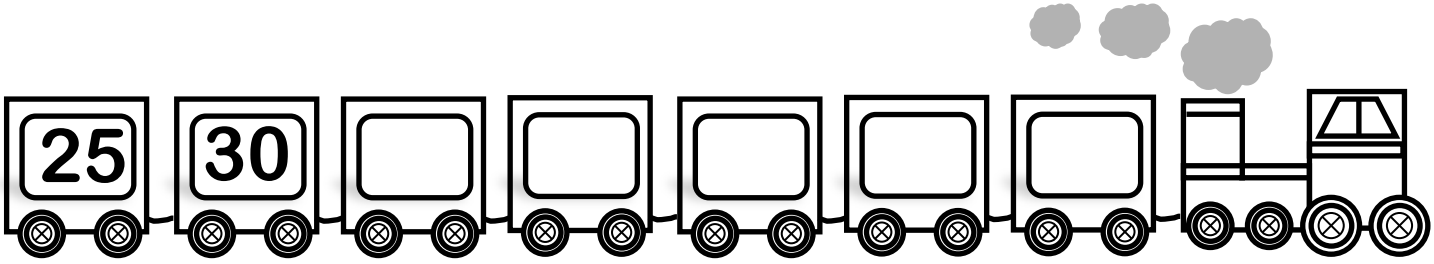

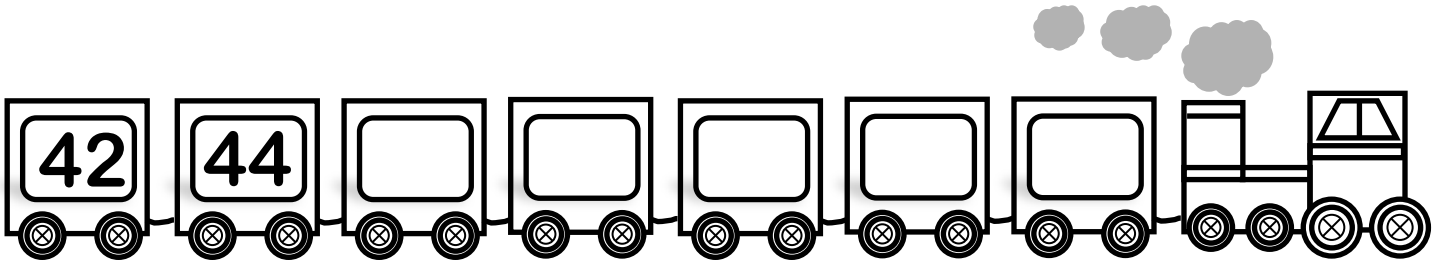

Fill in the missing numbers to continue the patterns.

How did you do?

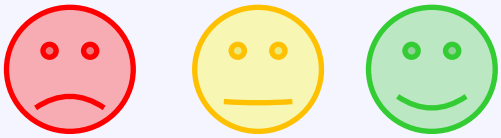

Your Score

_____

www.primarymathsworksheets.com