Name _____

Class _____

Date _____

Progression: Medium Year 2

Jumps of 2, 5 and 10

Add the correct number of jumps to each bead string. Write the number you get.

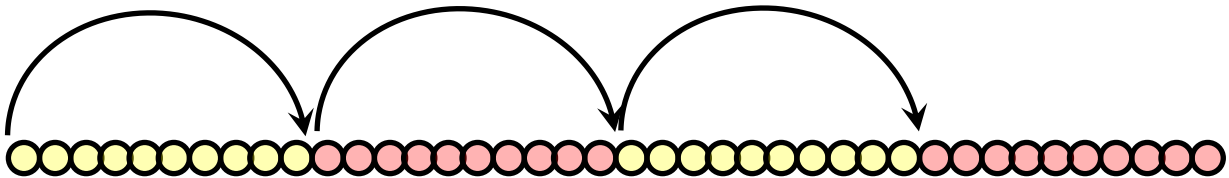

Three jumps of 10 ☐

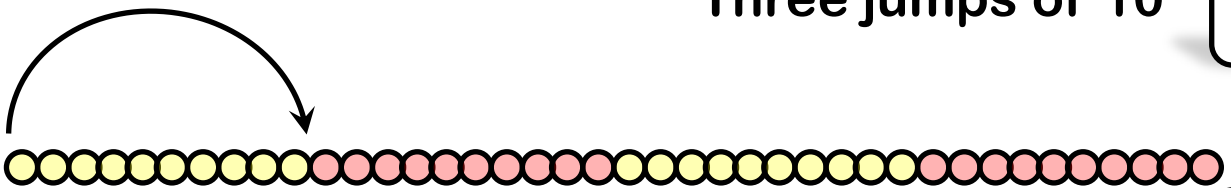

Four jumps of 10 ☐

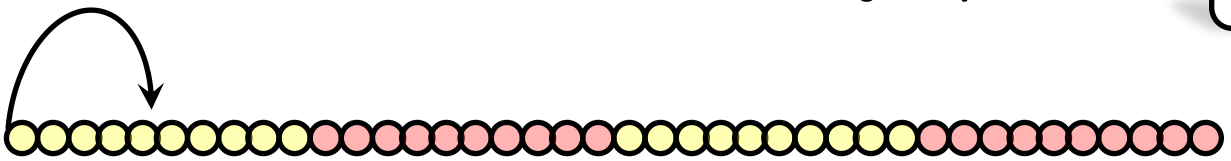

Three jumps of 5 ☐

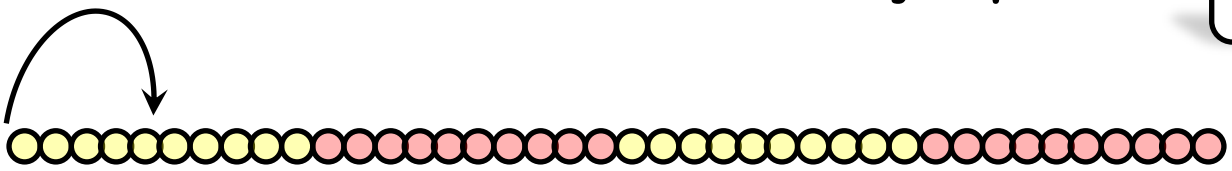

Five jumps of 5 ☐

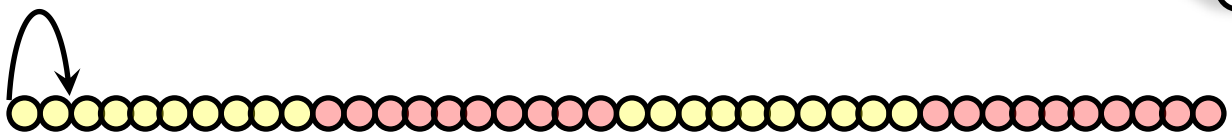

Three jumps of 2 ☐

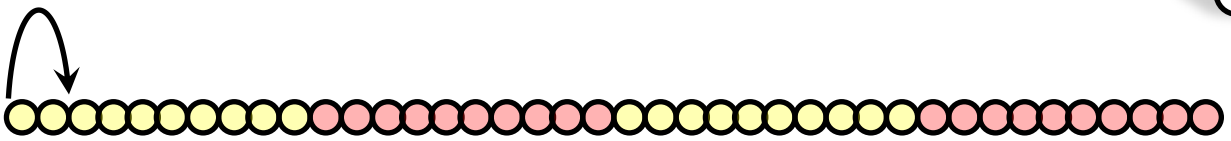

Eight jumps of 2 ☐

How did you do?

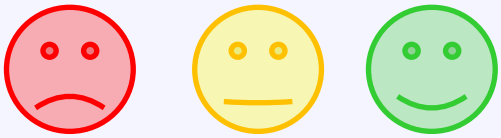

Your Score

_____

www.primarymathsworksheets.com