Name _____

Class _____

Date _____

Progression: Hard

Year 5

Number Lines (G)

Fill the missing numbers.

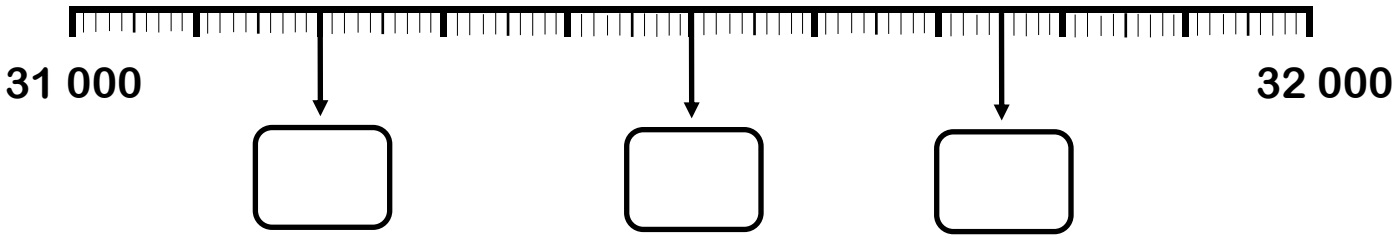

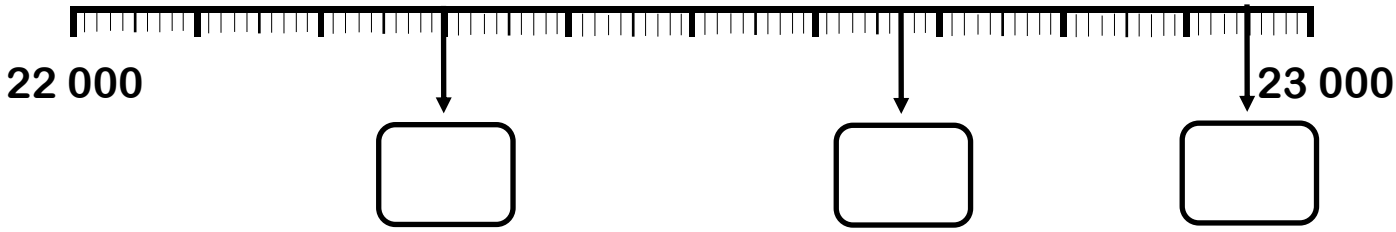

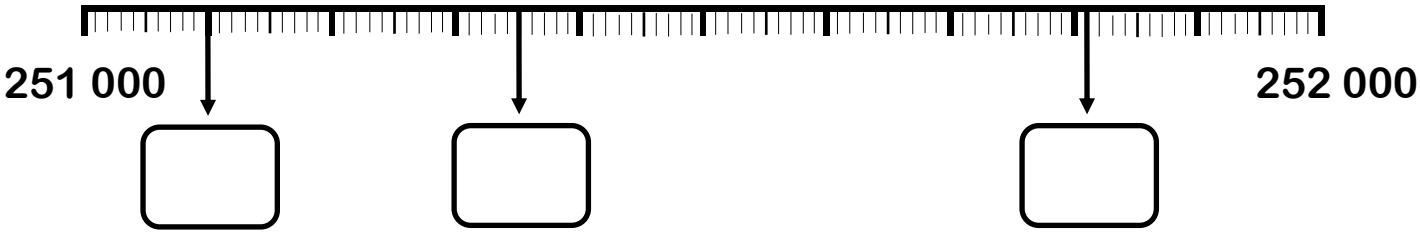

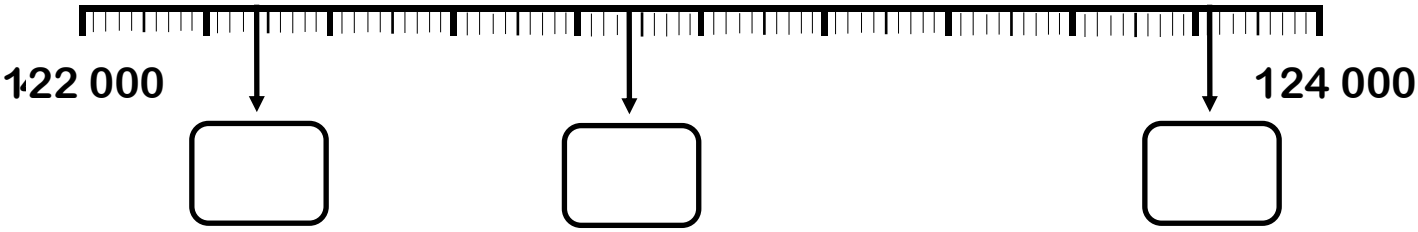

Place the numbers on the number line.

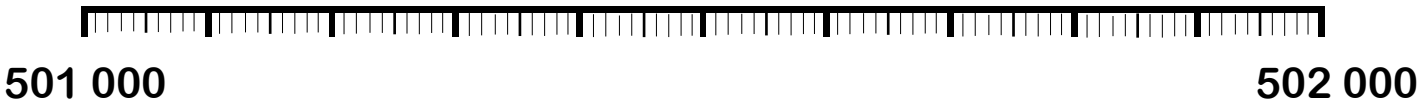

501 920 | 501 730 | 501 480 | 501 110 | 501 500

How confidently can you correctly position numbers on number lines?

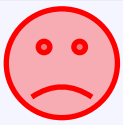
Not Confident

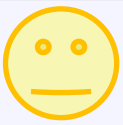
Fairly Confident

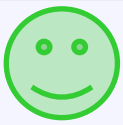
Very Confident

Your Score

_____

www.primarymathsworksheets.com