Name _____

Class _____

Date _____

Progression: Medium

Year 2

# Equal Groups (C)

Circle equal groups of the following.

## Groups of 3

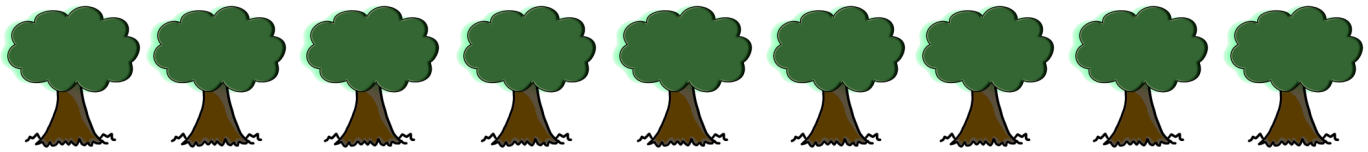

## Groups of 4

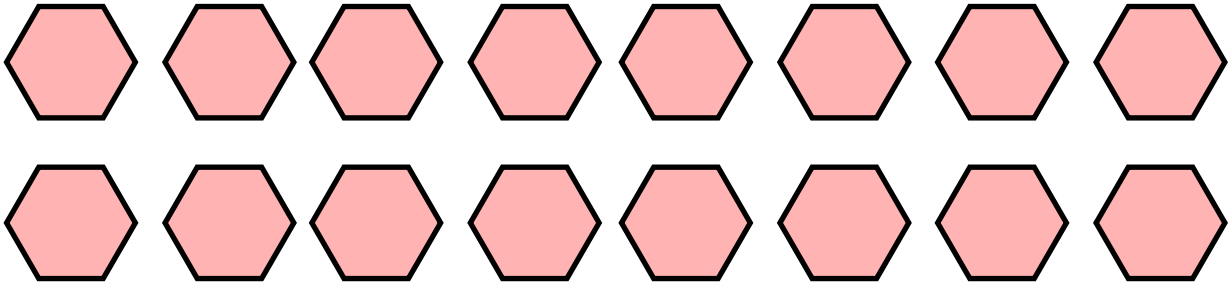

## Groups of 6

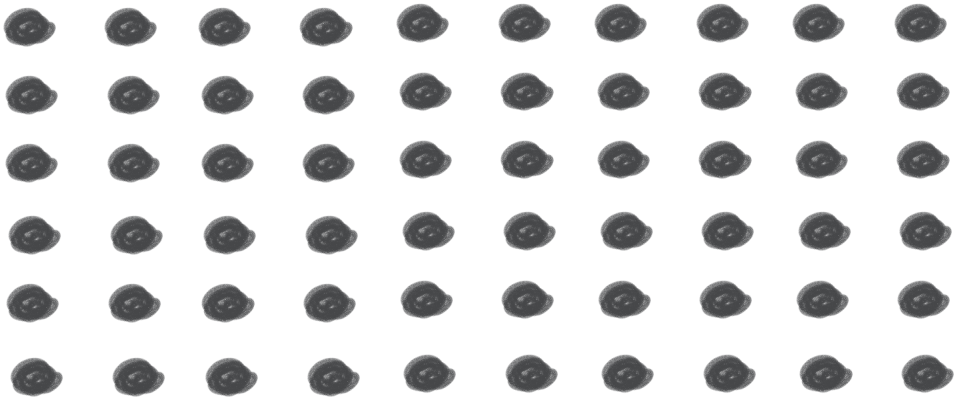

Sticker

How confidently can you circle into equal groups?

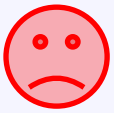

Not confident

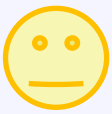

Fairly confident

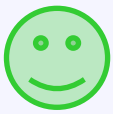

Very confident

Your Score

_____



www.primarymathsworksheets.com